T IS FOR TRANSPORTATION

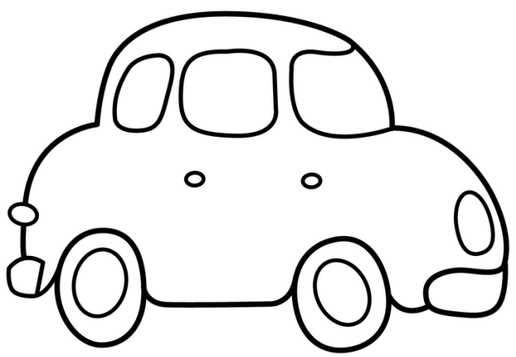

A is for auto

B is for bike/bus

C is for crosswalk

BICYCLE PATH

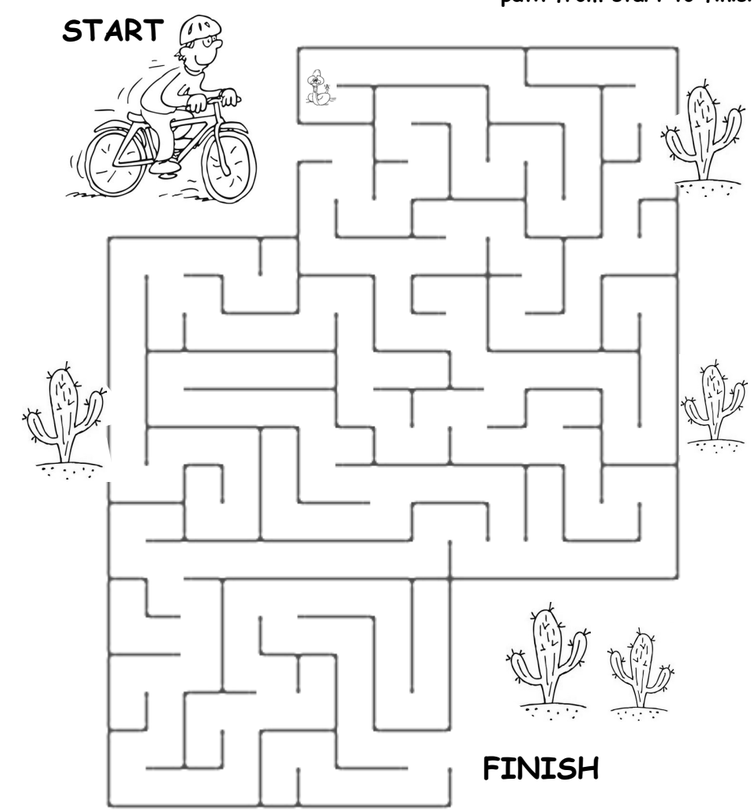

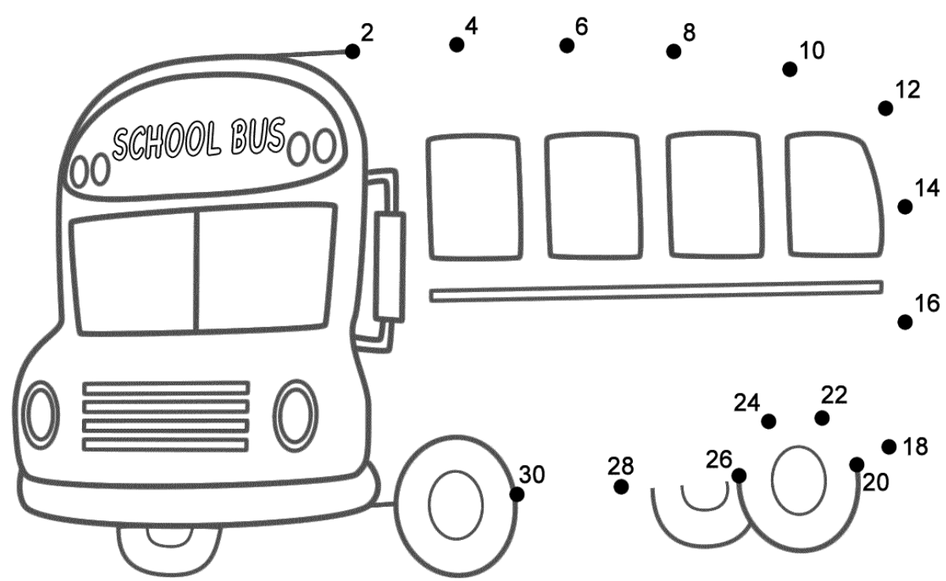

Draw along the correct path from start to finish!

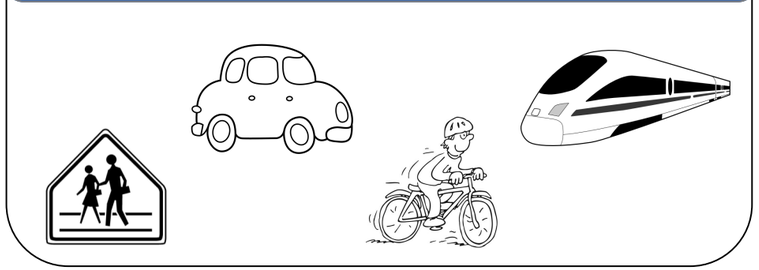

How will you get to work when you grow up?
CIRCLE YOUR RESPONSE

SA TOMORROW

/SATomorrow2040 @SATomorrow2040

www.SATomorrow.com

SA TOMORROW multimodal transportation plan